Year 1 Activities using numbers 0-20.

Fluency

1 Order the crayons from smallest to greatest.

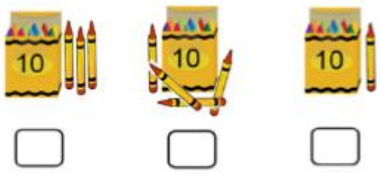

2 Draw counters in each box to make it correct.

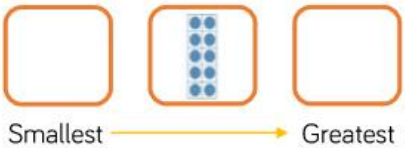

3 Complete.

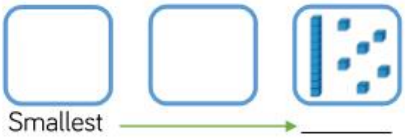

Problem solving.

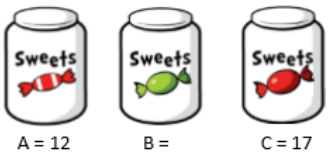

Sarah has three jars of sweets.

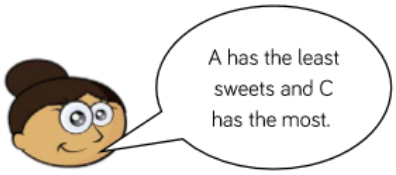

She says:

How many sweets could be in B?

Fill the gaps:

☐ is more than 15 but less than 20

☐ is less than eighteen but more than twelve.

What numbers could go in the boxes?

Explain your answer.

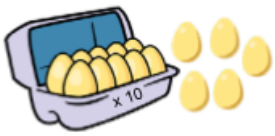

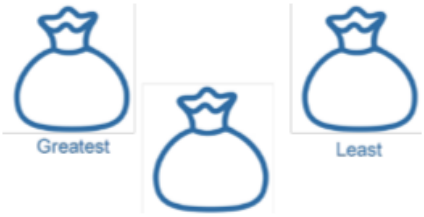

The eggs are put into the baskets.

All the eggs are used.

How many solutions can you find?
