Challenge Questions 0-100.

Fluency

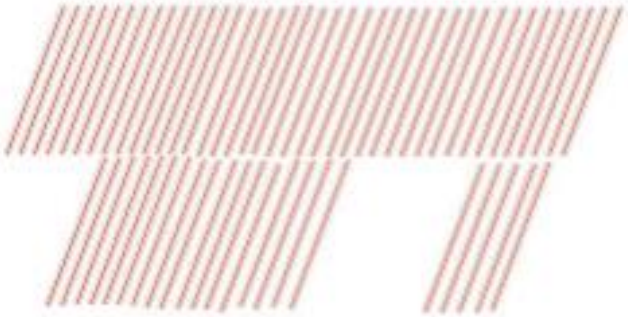

How many straws are there?
Bundle the straws in tens to make them easier to count.

Use the hundred square to:

- Count forwards from 80 to 92
- Count backwards from 73 to 65
- Write down the numbers between 68 and 81
- Find what number comes between 76 and 78

1	2	3	4	5	6	7	8	9	10
11	12	13	14	15	16	17	18	19	20
21	22	23	24	25	26	27	28	29	30
31	32	33	34	35	36	37	38	39	40
41	42	43	44	45	46	47	48	49	50
51	52	53	54	55	56	57	58	59	60
61	62	63	64	65	66	67	68	69	70
71	72	73	74	75	76	77	78	79	80
81	82	83	84	85	86	87	88	89	90
91	92	93	94	95	96	97	98	99	100

Problem solving.

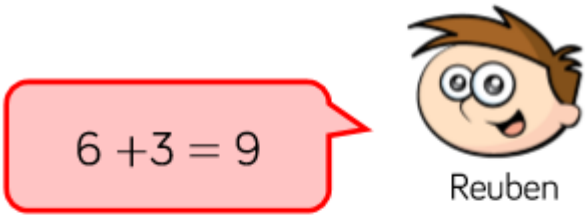

Reuben represents his calculation with number shapes.

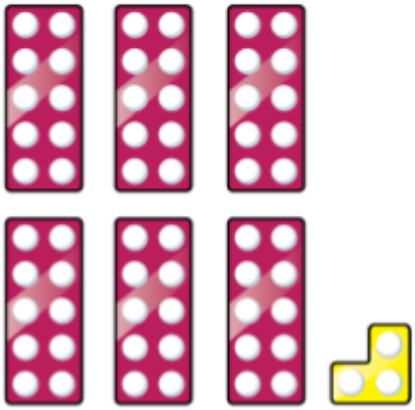

Explain the mistake Reuben has made.

Circle the mistake in each sequence.

- 34, 35, 36, 38, 39
- 98, 97, 96, 95, 93
- 78, 79, 18, 81, 82