Teddy Bears' Piggy Banks

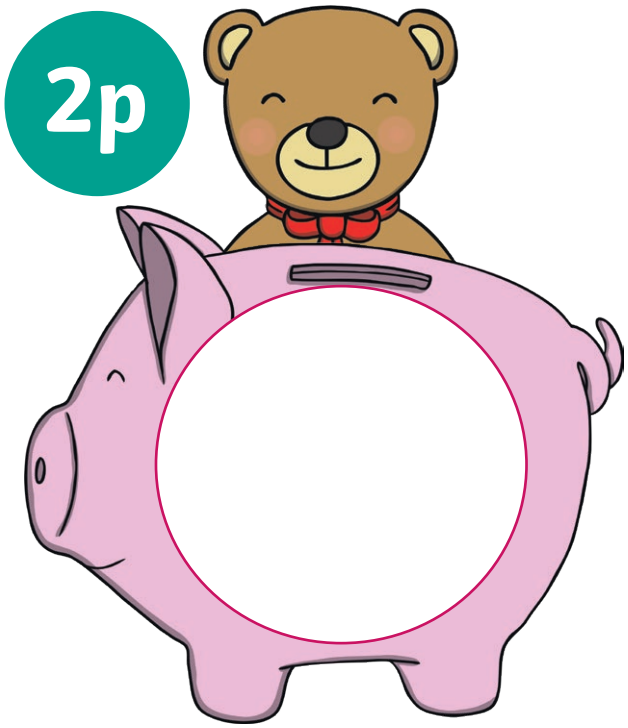

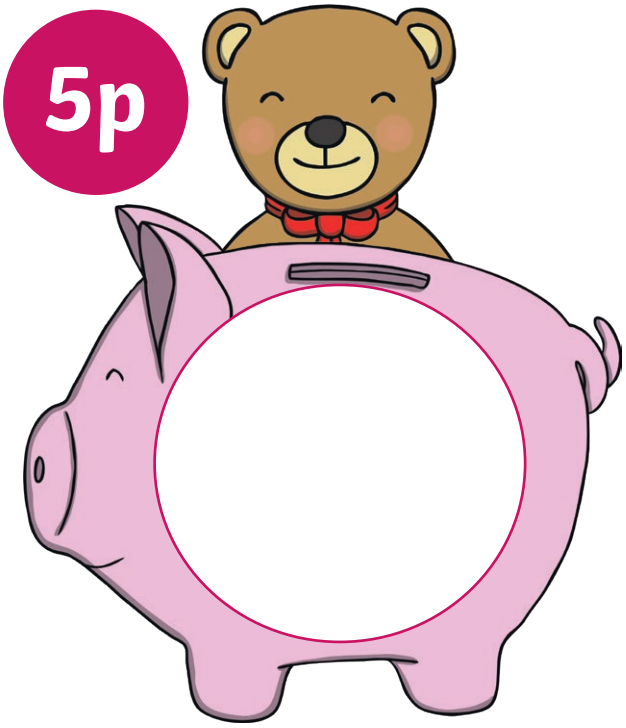

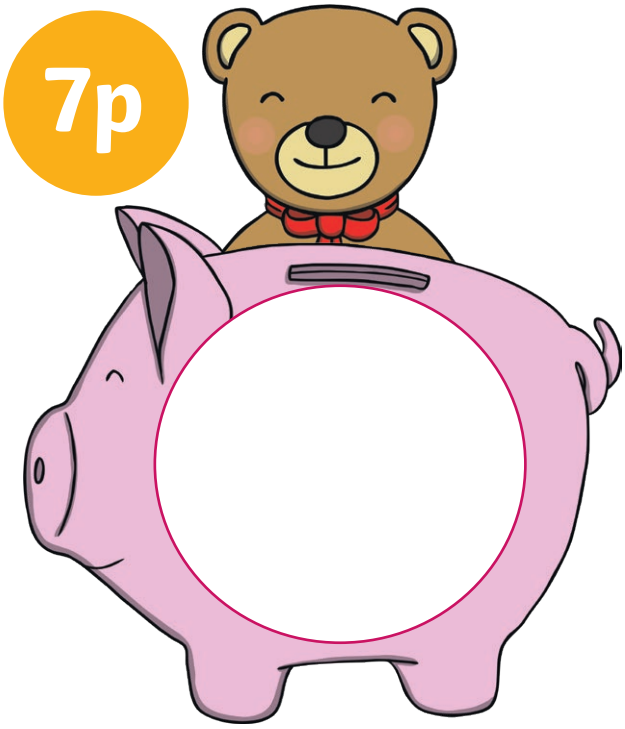

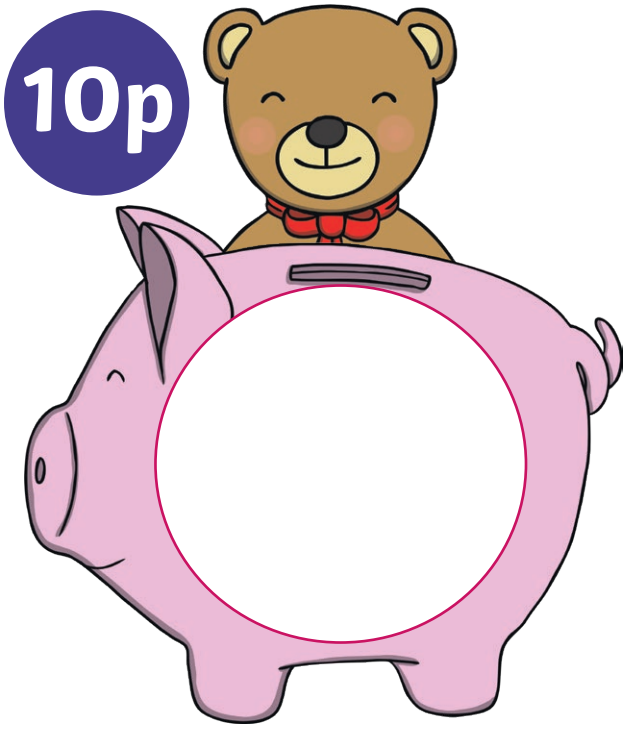

Each teddy has a different amount of money in their piggy bank, but the coins are all mixed together! Can you use the coins to put the correct amount back into each piggy bank?

Does each teddy have the right amount of money? How do you know? Which coins did you use?

visit twinkl.com

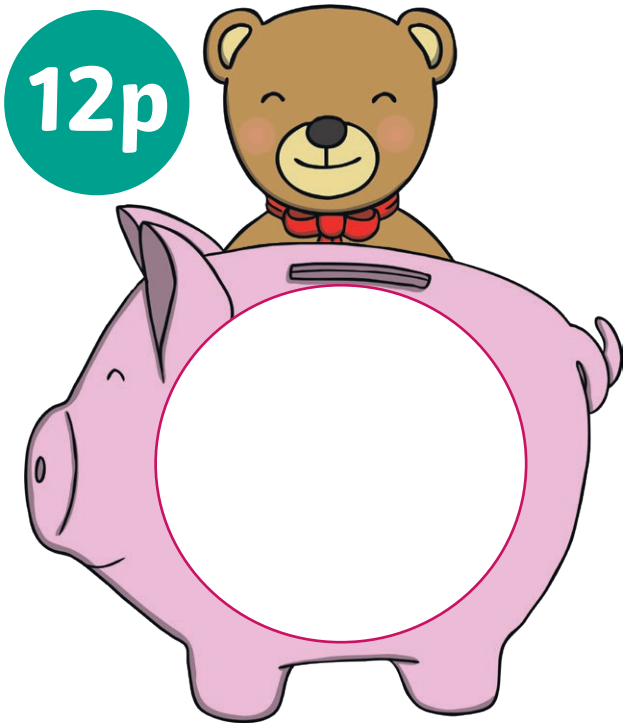

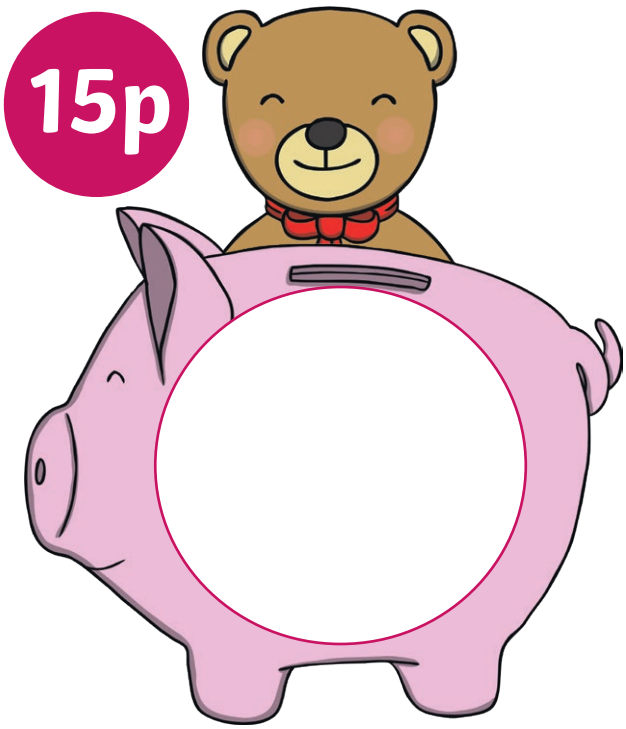

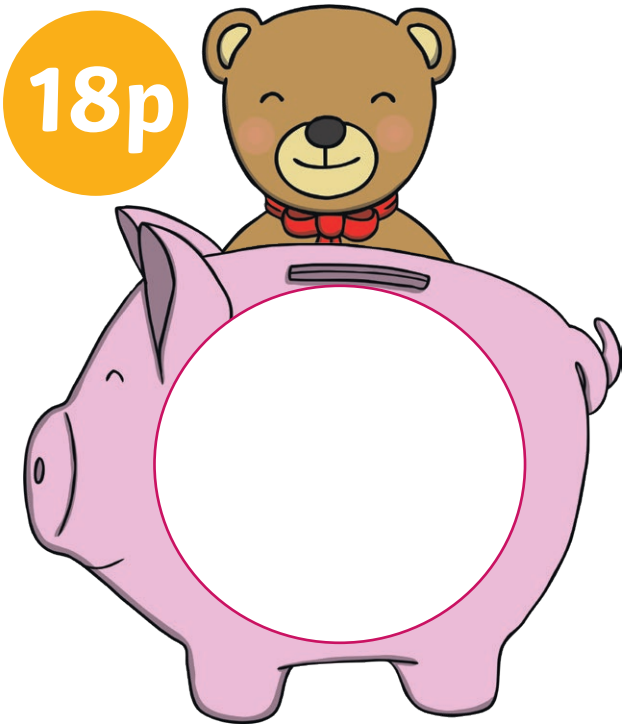

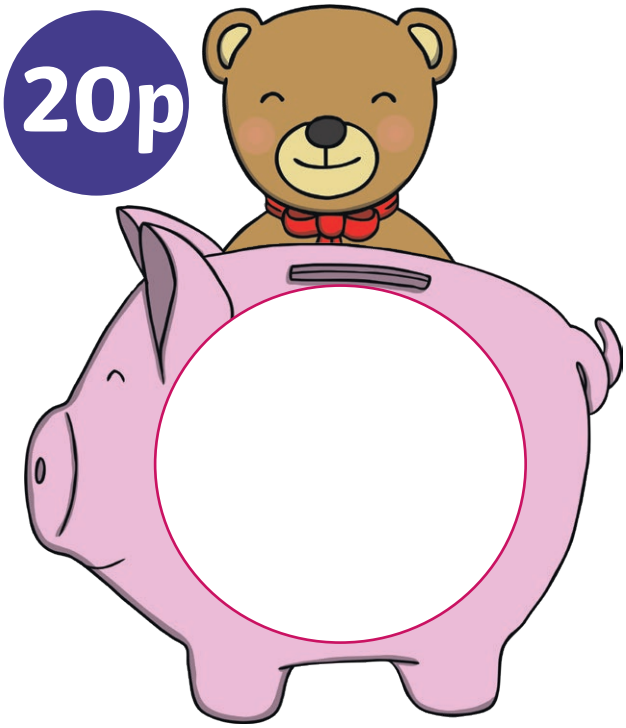

Does each teddy have the right amount of money? How do you know? Which coins did you use?

visit twinkl.com

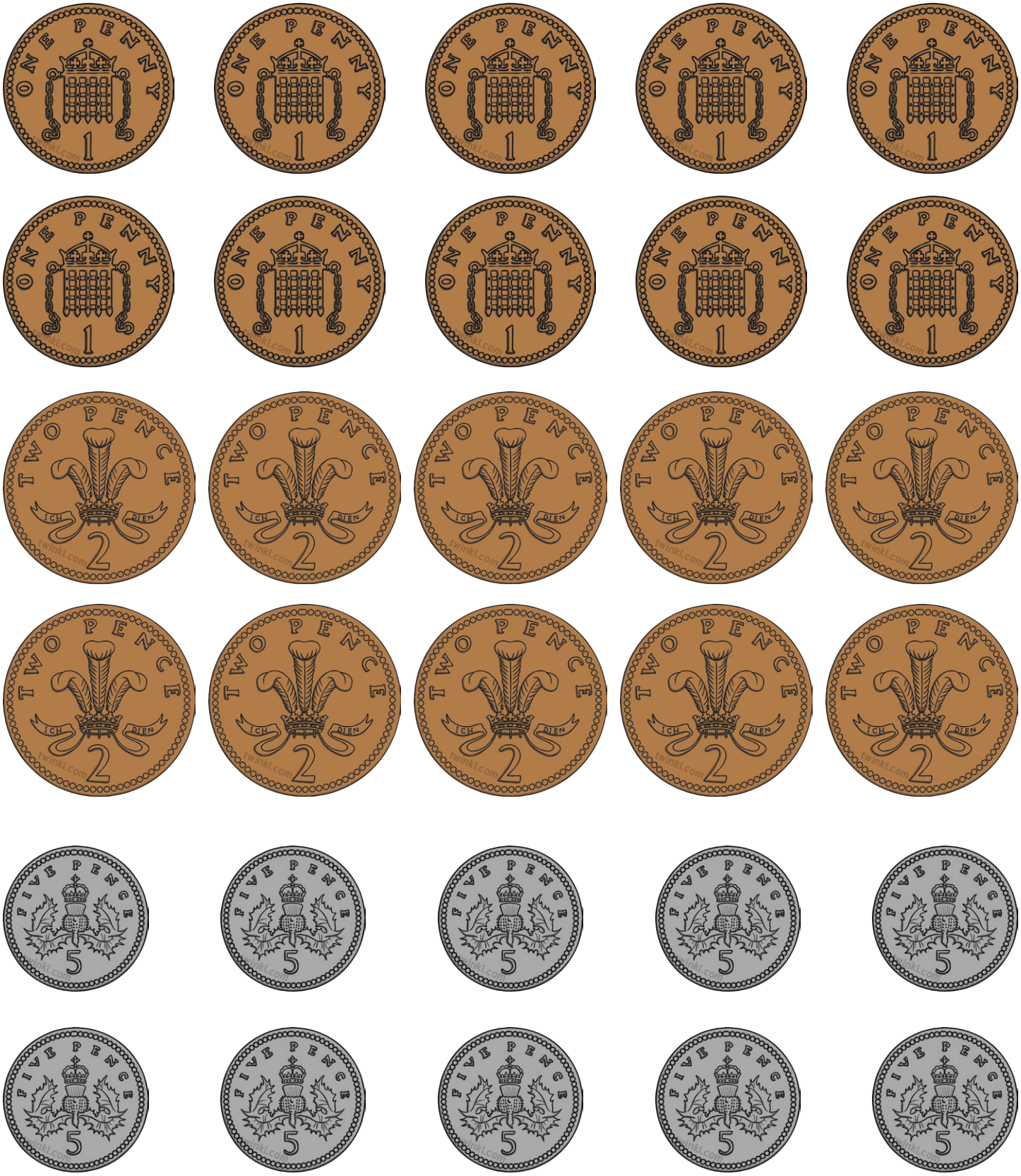

visit twinkl.com

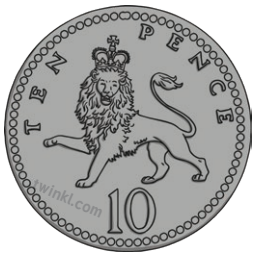

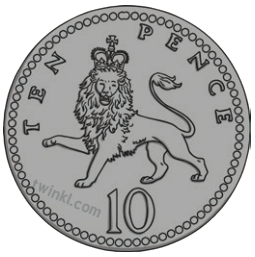

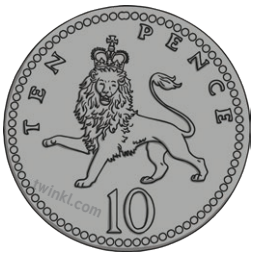

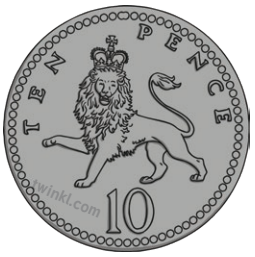

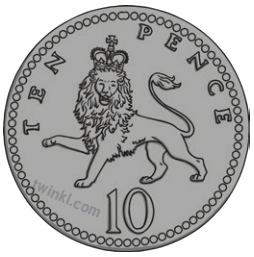

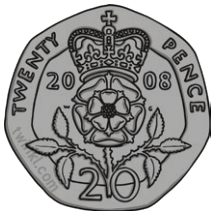

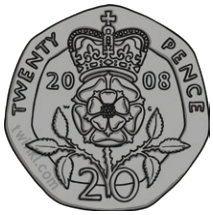

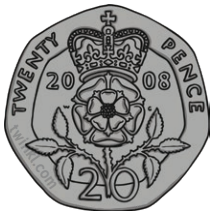

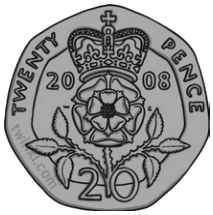

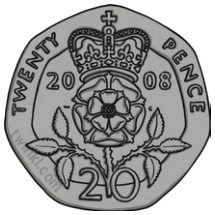

visit twinkl.com