Easter Egg Fractions

I can model and represent fractions including $\frac{1}{2}$ $\frac{1}{3}$ $\frac{1}{4}$ and $\frac{1}{5}$. (ACMNA058)

Count the collection of eggs and then draw the given fraction inside each of the baskets.

1.

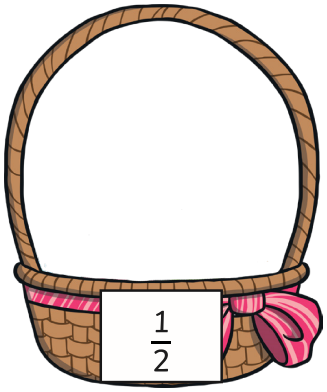

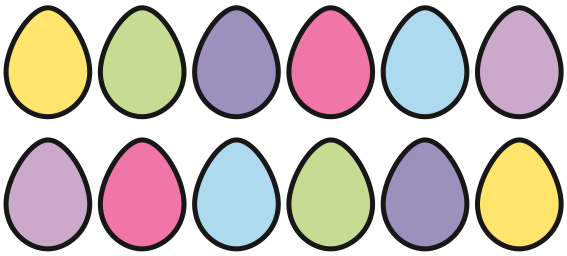

2.

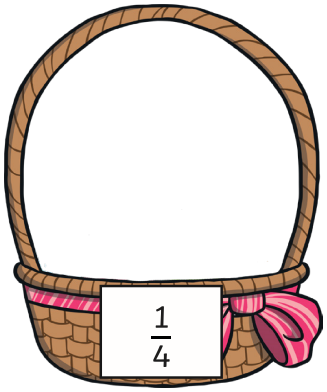

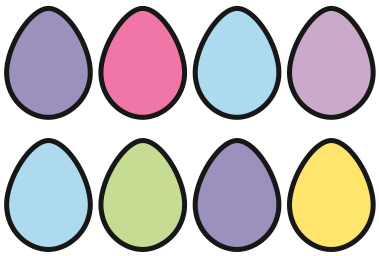

3.

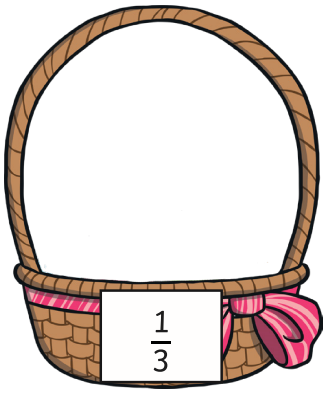

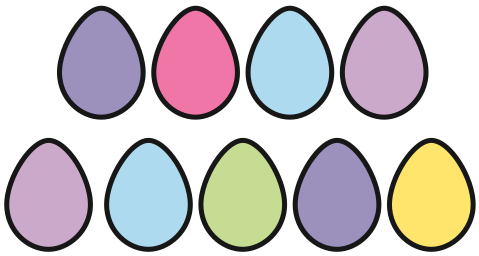

4.

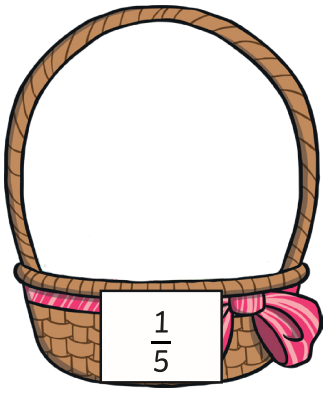

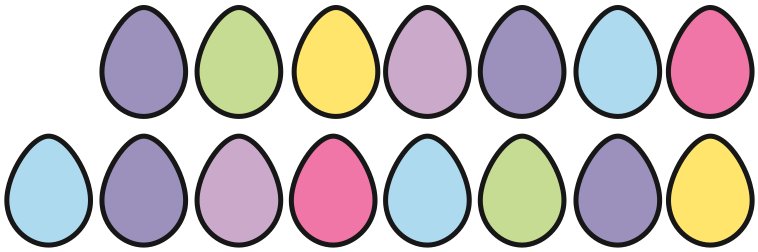

visit twinkl.com

5.

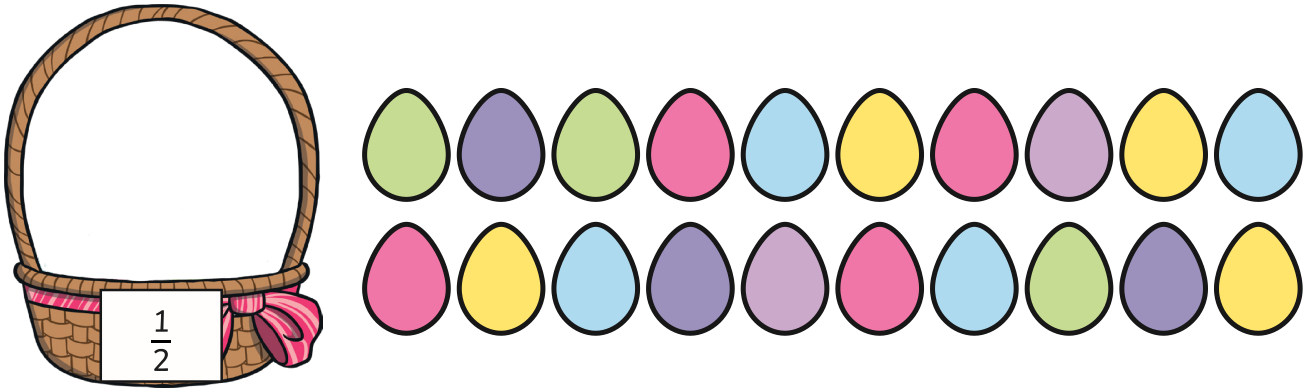

6.

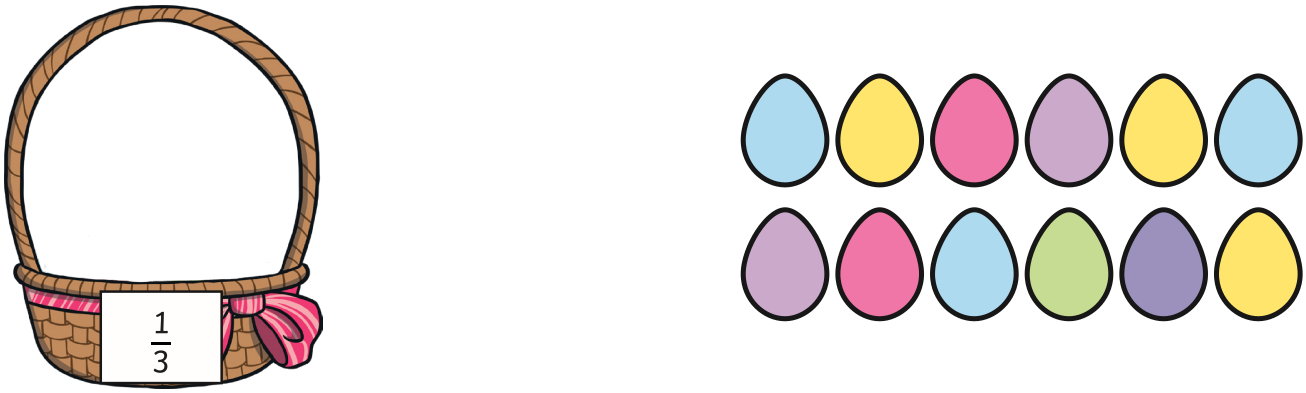

7.

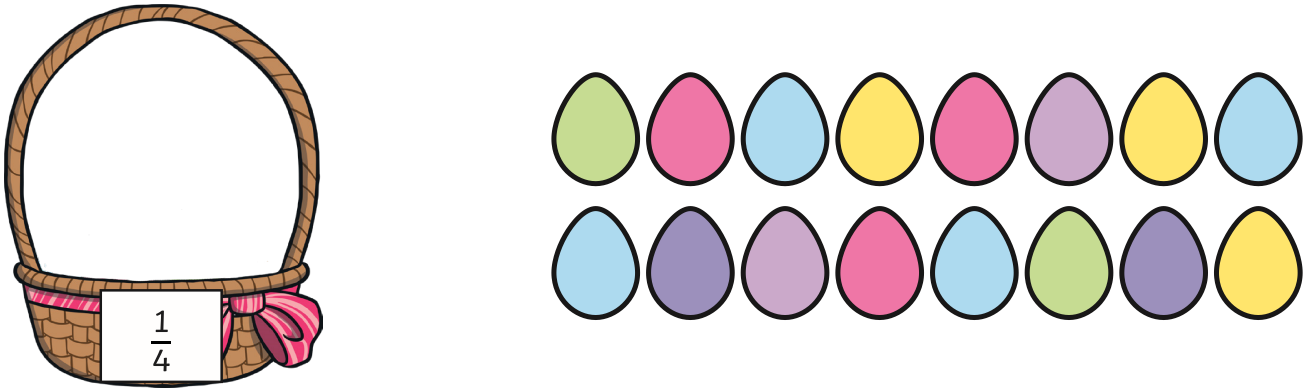

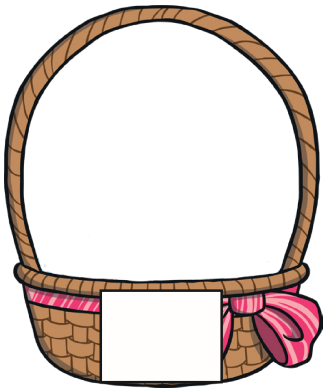

Draw your own collection of eggs and a fraction of them inside the basket. Don't forget to write on the basket what the fraction is!

visit twinkl.com