O'clock and Half Past

1.

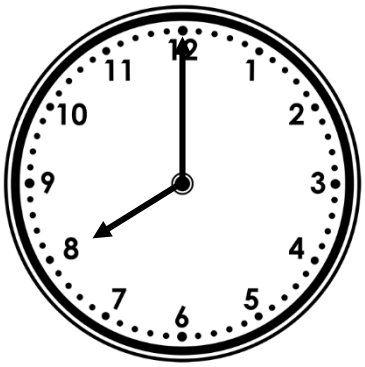

Use the rule to complete the table.

Rule: The minute hand moves clockwise half a turn.

Starting time	Time after 3 half turns	Time after 6 half turns	Time after 9 half turns	Time after 12 half turns	Time after 15 half turns

Is there a pattern? Explain.

DP

2.

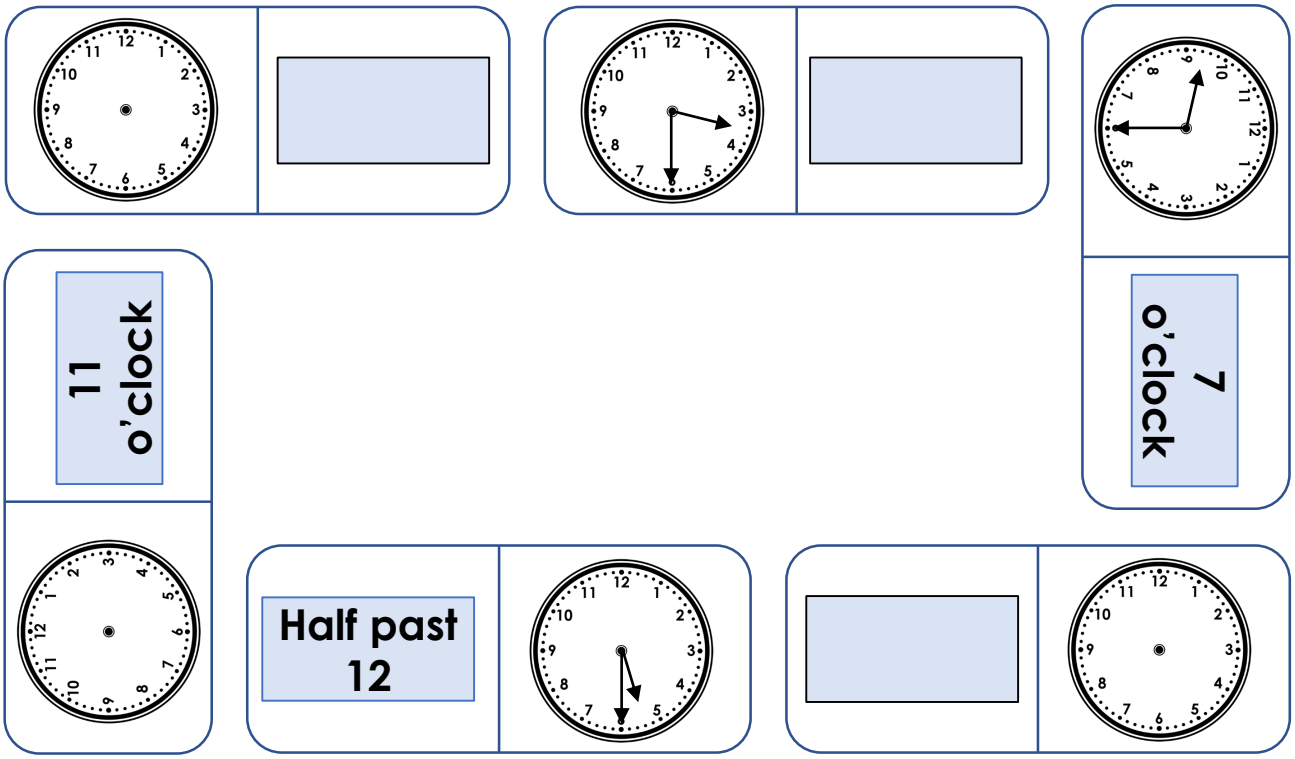

Miss Cook is making some loop cards about telling the time. Help Miss Cook by adding the missing hands or time written in words on the loop cards.

DP

© Classroom Secrets Limited 2019