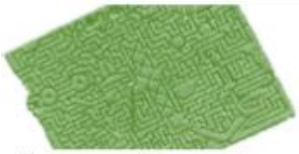

Amazing Maze Craze

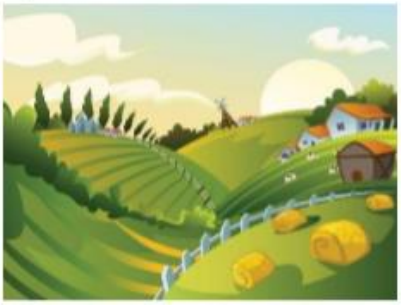

Farmer Doug has asked your school to think of ways to use his spare field. He will share any money he makes with the school. Your class has suggested planting a maze.
You are helping to make sure the idea becomes reality!

The maize needs to be fully accessible for people with all sorts of mobility needs.

The corners must all be planted at obtuse angles to ensure crutch and wheelchair users can move freely.

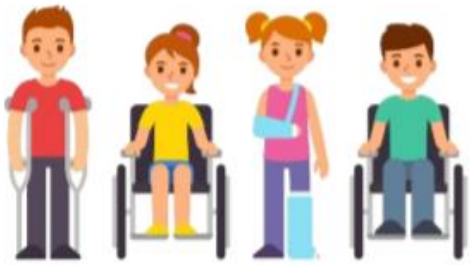

1.

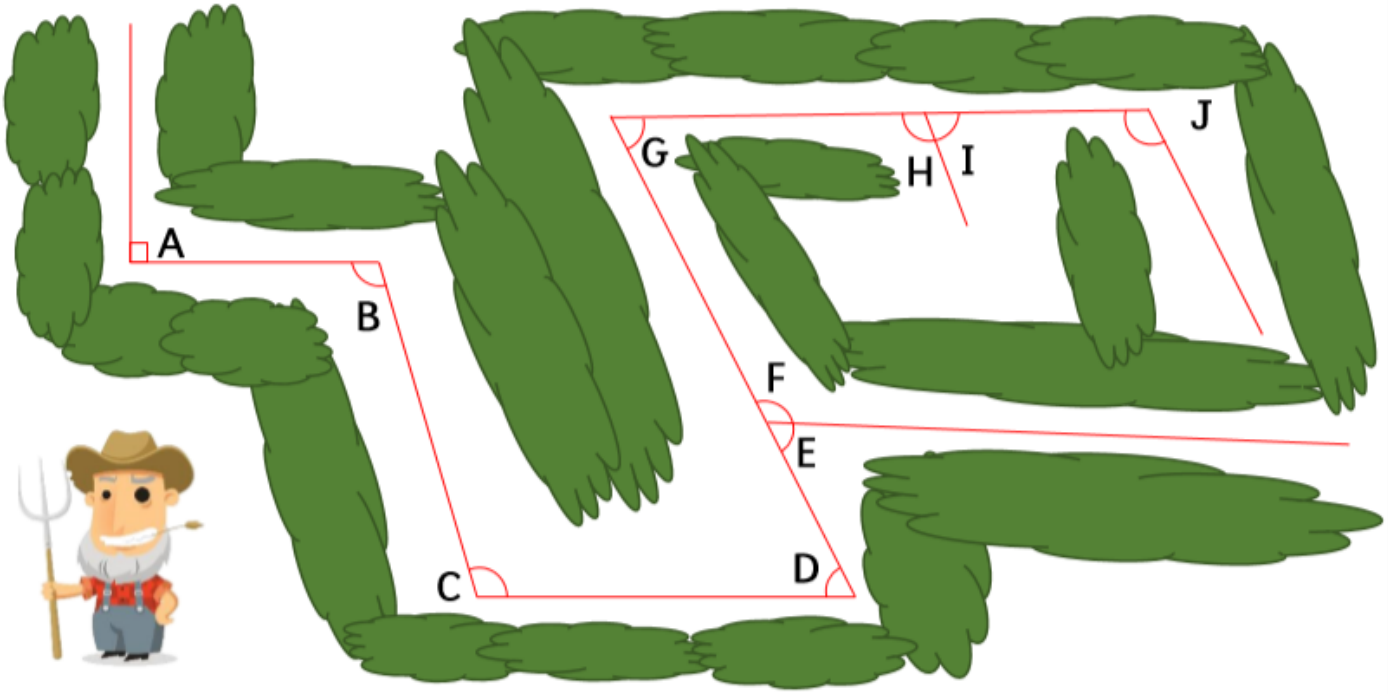

Tick any corners which will need to be widened.

A	B	C	D	E	F	G	H	I	J

Inside the maze there are challenge tasks for the families to work on together. There is a giant rubber band peg board with the challenge to create 4 angles in order from smallest to largest.

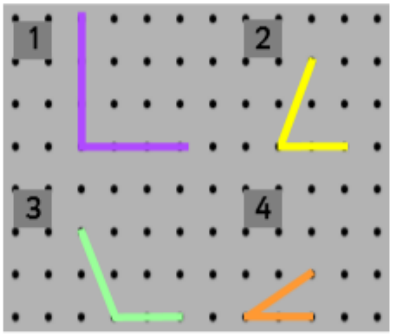

2. Did they get it right?
Explain your answer.

The second challenge in the maze is a shape board, families have to compare the size of the angles.

3.

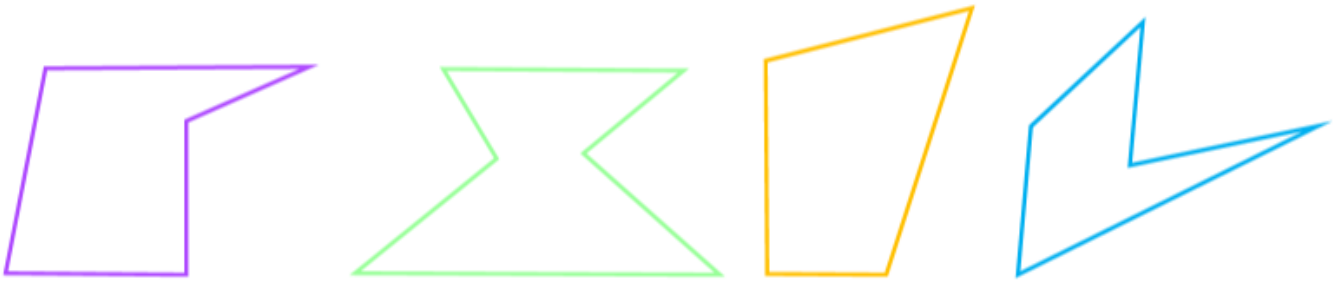

Tick the smallest angle and circle the largest in each irregular shape.

The families will have a long flag to wave overhead if they get lost (or give up!) and need to be rescued. Farmer Doug only has limited fabric and he has drawn his plan for the flags below.

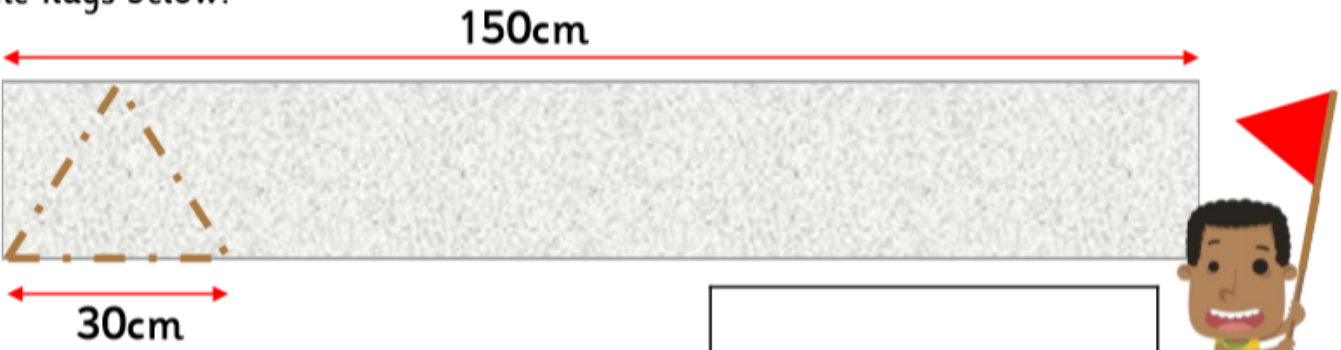

4. How many more equilateral triangles can he fit on the fabric? Explain your answer.

One of your class mates has spotted there are different types of triangles which could be used for the flags. Farmer Doug decides he will have blue equilateral triangles flags, red right angled triangle flags and green isosceles triangle flags.

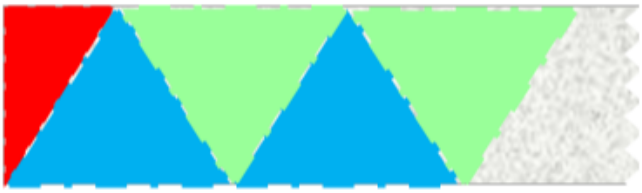

5. Has he coloured coded the first few flags correctly? Explain your answer.

Farmer Doug has ordered 3 mirrors for the a crazy mirror challenge but he can't remember the name of the shapes he ordered.

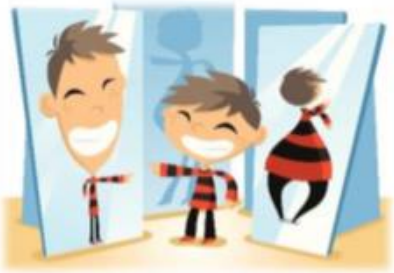

6.

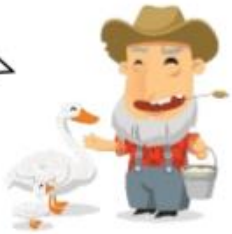

Using the clues work out the shapes of the mirrors he has ordered?

The first had 4 equal sides, 2 acute and 2 obtuse angles.

I know one had 2 sets of parallel sides. One set equal but shorter than the other set. 2 acute 2 obtuse angles.

The third had 4 right angles and 2 pairs of equal parallel sides, one pair longer than the other.

He wants to order two more mirrors, he draws you a clue.

A 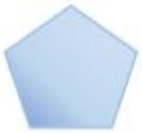

B 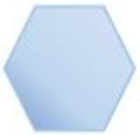

7. Describe the mirrors for the order form below:

	Mirror shape name	Number of parallel Sides	Number of internal angles	Type of angles: acute or obtuse
A				
B				

You have so many ideas for the challenges you need to change the maze plan to fit them all in!

8.

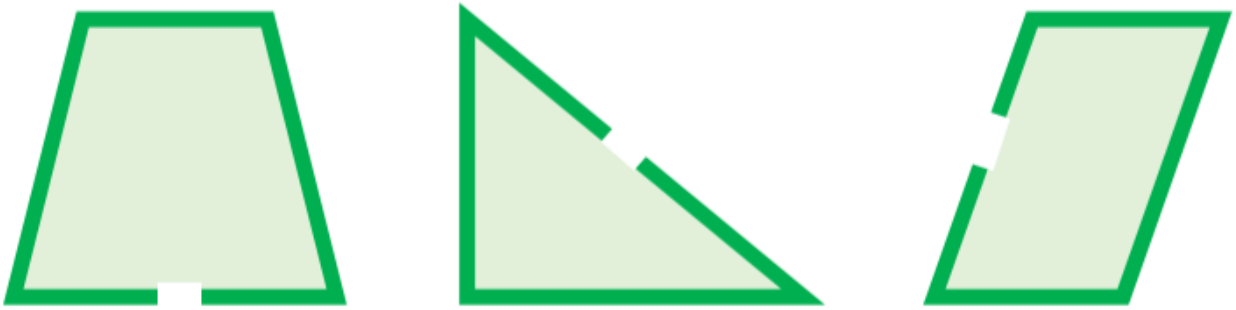

If extra hedges were planted in the shapes below, how could they be split to create two symmetrical areas for each space?

9.

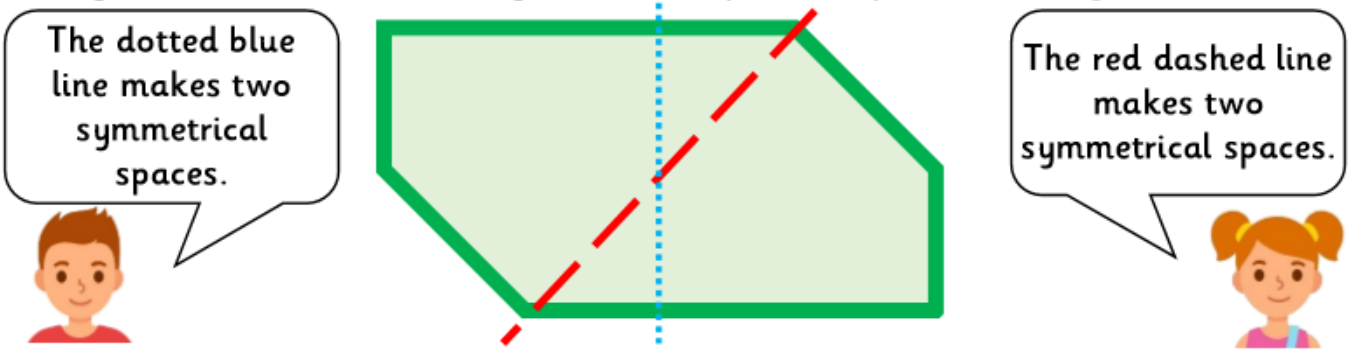

Tiger and Shannon cannot agree how to split this space so it is symmetrical.

Can you help them agree? Explain your answer.

The maze is such a success you decide to extend using some existing hedges.

10.

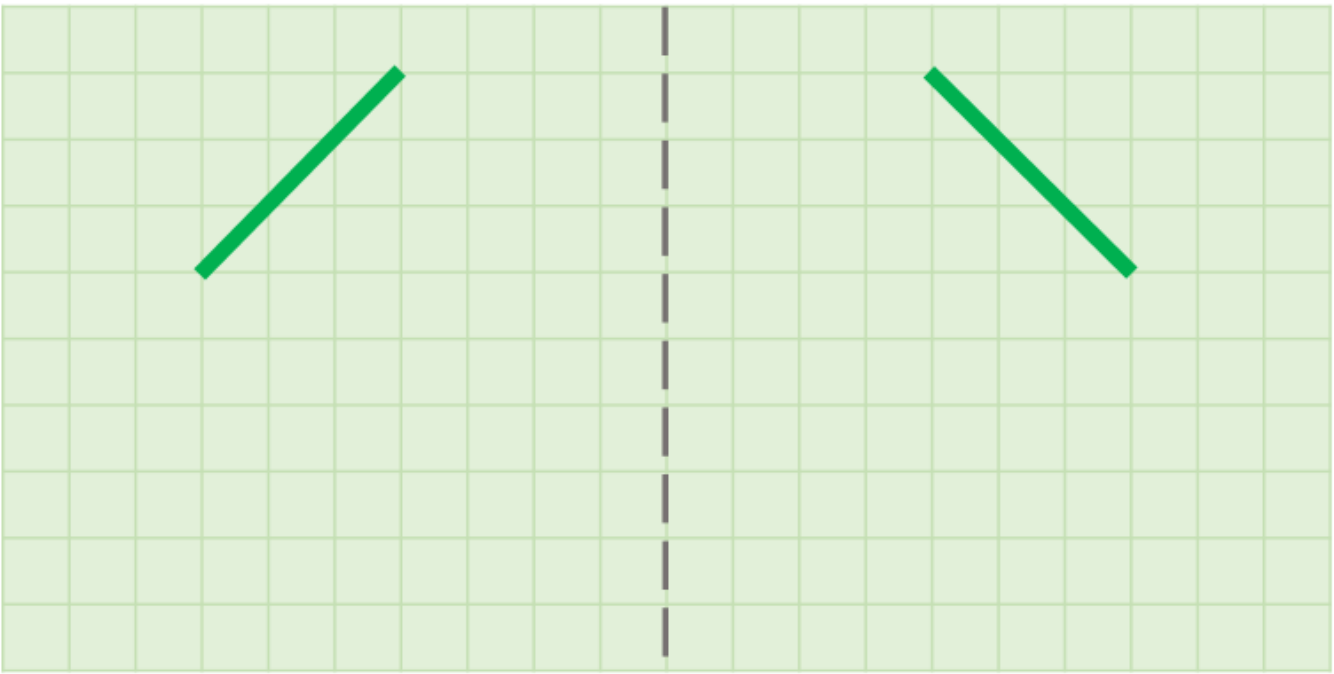

Design your own symmetrical space using the hedges already given. Your space can be any shape so long as it is symmetrical… let your imagination run wild!

Well done! Your tourist attraction has been awarded a 'must visit' rosette from the local summer activities magazine. Here are some of the customer comments…

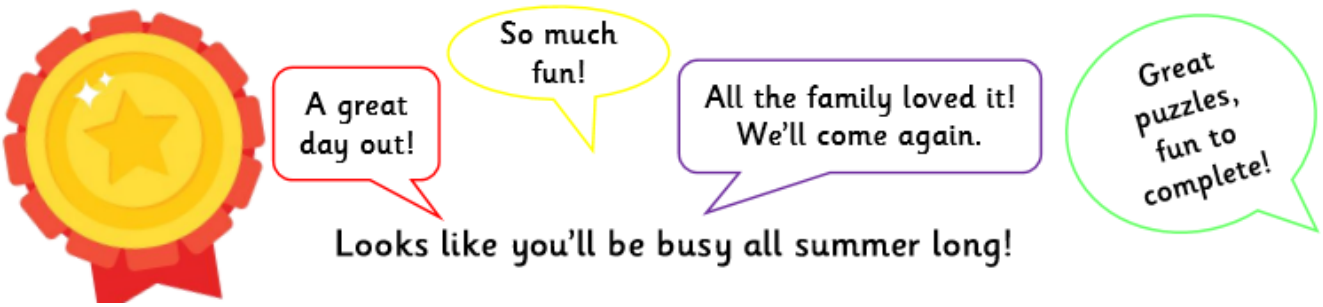

Looks like you'll be busy all summer long!