Subtraction crossing 10 Problem solving – medium.

Subtraction Crossing 10 1

4a.

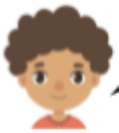

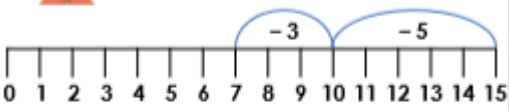

Milo says,

I start on 15. I subtract 5 and then I subtract 3. What number will I land on?

Write the calculation to match.

☐ – ☐ = ☐

PS

5a. True or false?

17 – 9 = 6

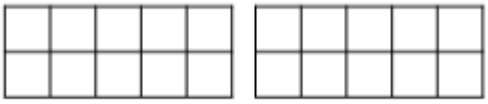

Use the ten frames to prove your answer.

R

Subtraction Crossing 10 1

4b.

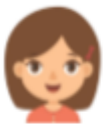

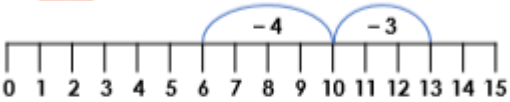

Alex says,

I start on 13. I subtract 3 and then I subtract 4. What number will I land on?

Write the calculation to match.

☐ – ☐ = ☐

PS

5b. True or false?

12 – 5 = 7

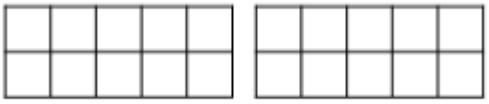

Use the ten frames to prove your answer.

R

6a.

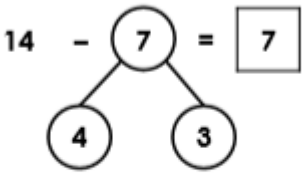

Sarah is using a part-whole model to subtract.

14 – 4 = 10 → 10 – 3 = 7

Is she correct? Explain your answer.

R

6b.

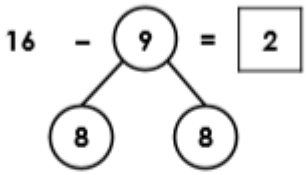

Abdul is using a part-whole model to subtract.

16 – 8 = 10 → 10 – 8 = 2

Is he correct? Explain your answer.

R