Area of Parallelograms

I can measure accurately and calculate the area of a parallelogram.

Measure the base and height and calculate the **area** of each parallelogram.

1.

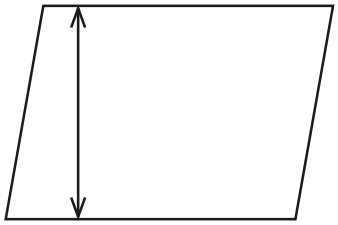

Area =

2.

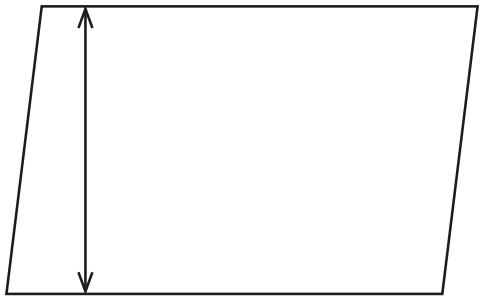

Area =

3.

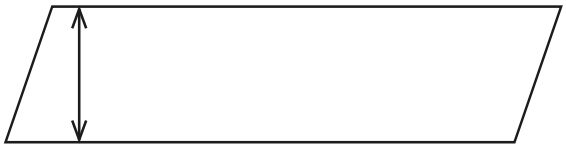

Area =

4.

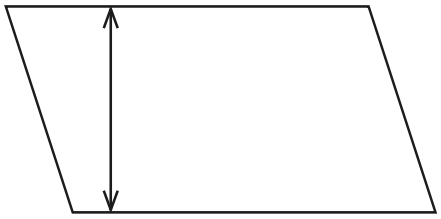

Area =

5.

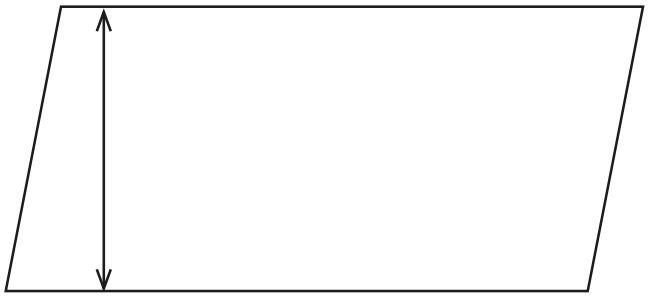

Area =

6.

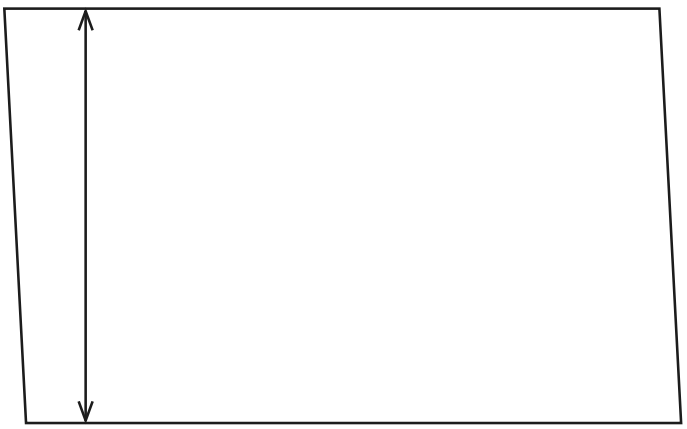

Area =