Year 1 Subtraction Fluency – harder.

Subtraction – Not Crossing 10

9a.

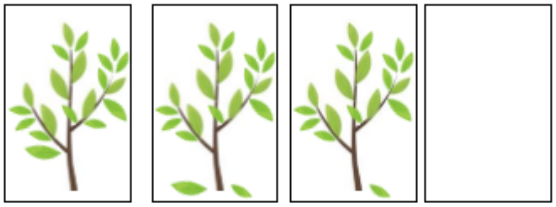

Draw a picture to finish the story and write a calculation to match.

There were leaves on a tree. | Two fell off. | One more fell off. | How many are left?

☐ – ☐ – ☐ = ☐

GD VF

Subtraction – Not Crossing 10

9b.

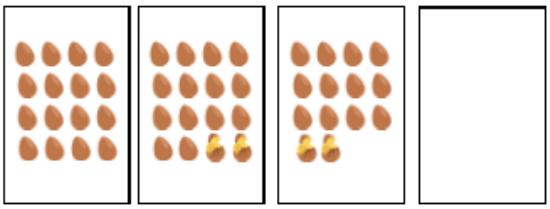

Draw a picture to finish the story and write a calculation to match.

There were sixteen eggs. | 2 eggs hatched. | Two more hatched. | How many are left?

☐ – ☐ – ☐ = ☐

GD VF

10a. True or false?

18 – zero > 16 – one – one

GD VF

10b. True or false?

fifteen – 0 = 18 – two – one

GD VF

11a. Complete the bar model using the story below.

Ben has 18 buttons.
4 are green. Three are blue.
The rest are yellow.

eighteen		
4	3	

GD VF

11b. Complete the bar model using the story below.

Nina has twenty shapes.
2 are circles. 6 are rectangles.
The rest are squares.

20		
2	six	

GD VF

12a.

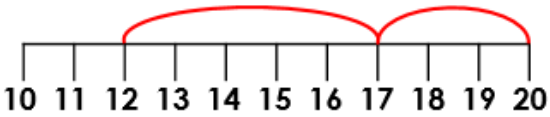

Complete the calculation using the number line below.

☐ – ☐ – ☐ = ☐

GD VF

12b.

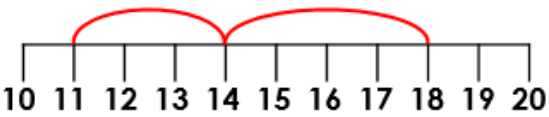

Complete the calculation using the number line below.

☐ – ☐ – ☐ = ☐

GD VF