# Year 1 Fact Families Problem Solving – medium.

## Related Facts

**4a. Which representation below matches the calculation 16 – 4 = 12?**

A.

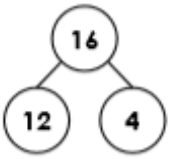


B.

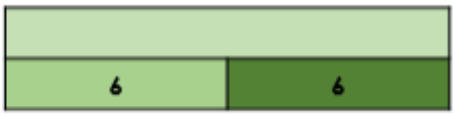


Explain your answer.

R

## Related Facts

**4b. Which representation below matches the calculation 8 + 7 = 15?**

A.

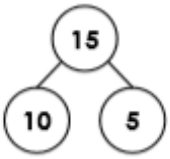


B.

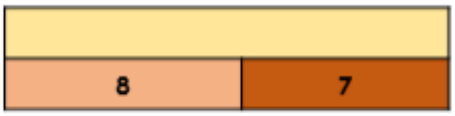


Explain your answer.

R

**5a. Use the digit cards to complete the related facts below.**

10 9 19

☐ + ☐ = 19

☐ + 9 = ☐

19 – ☐ = ☐

☐ – ☐ = 10

PS

**5b. Use the digit cards to complete the related facts below.**

7 5 12

5 + ☐ = ☐

☐ + ☐ = 12

12 – ☐ = ☐

☐ – 5 = ☐

PS

**6a.**

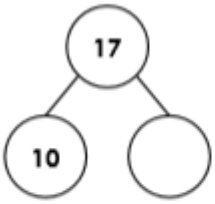

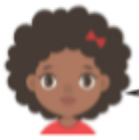

**Jen is completing a part-whole model.**

If 17 – 10 = 7, the missing number is 7.

Is Jen correct? Prove it.

R

**6b.**

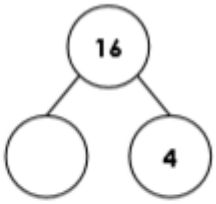

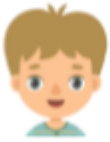

**Milo is completing a part-whole model.**

16 + 4 = 20, so the missing number is 20.

Is Milo correct? Prove it.

R