Number Shapes Number Bonds to 5 Missing Numbers

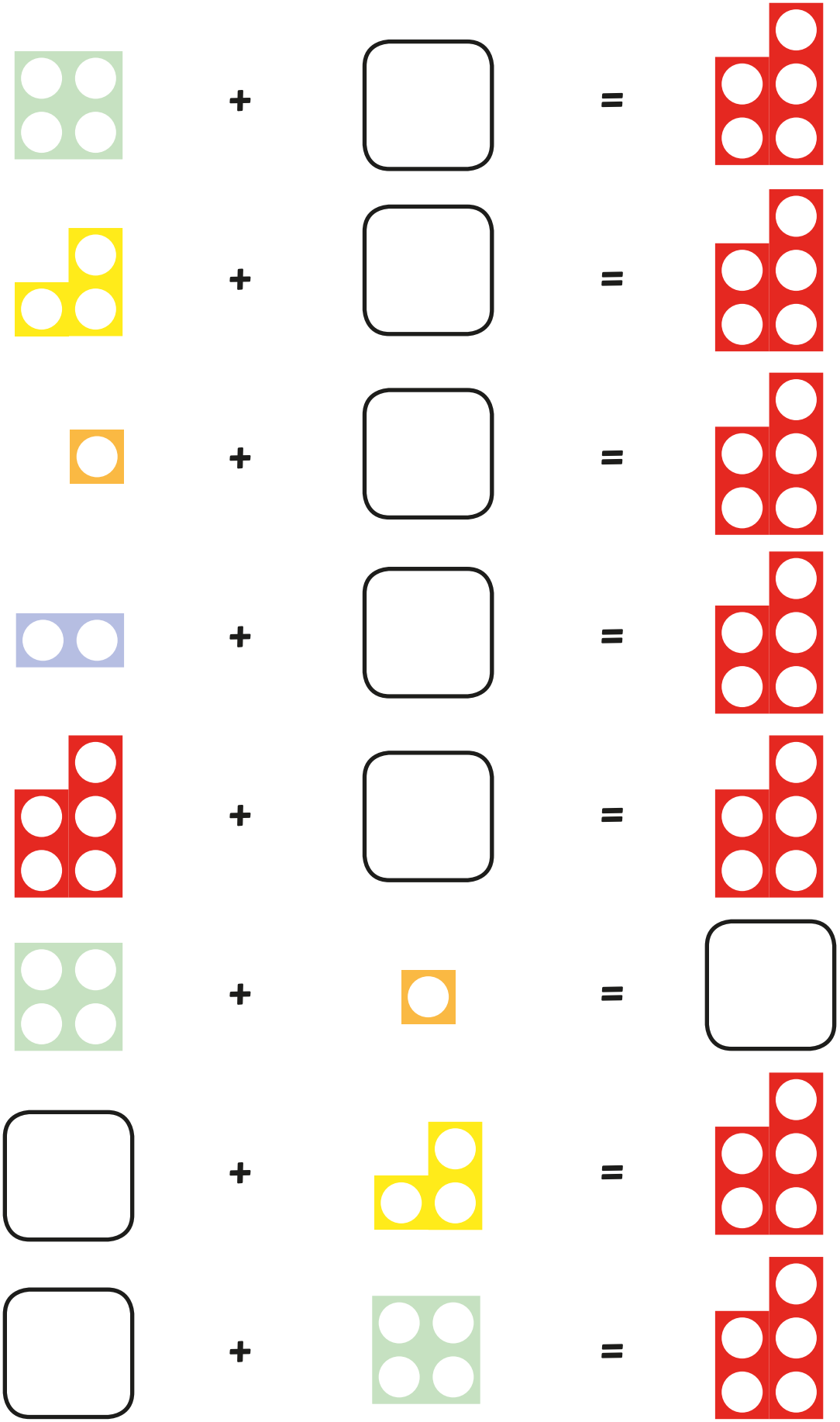

Use the number shapes to work out the missing number in each question.