Mrs. Gregory & Mrs. Postlethwaite's group – Gold Reasoning and problem solving

**7a.**

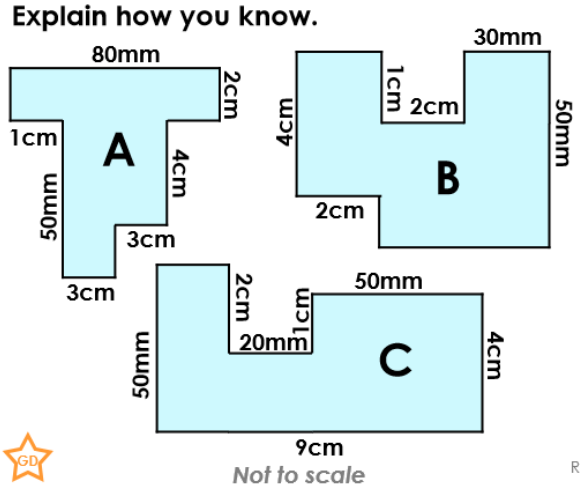

**Which shape is the odd one out? Explain how you know.**

Not to scale

**7b.**

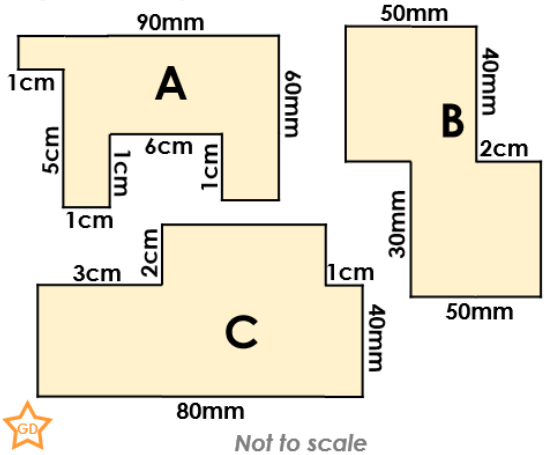

**Which shape is the odd one out? Explain how you know.**

Not to scale

**8a.**

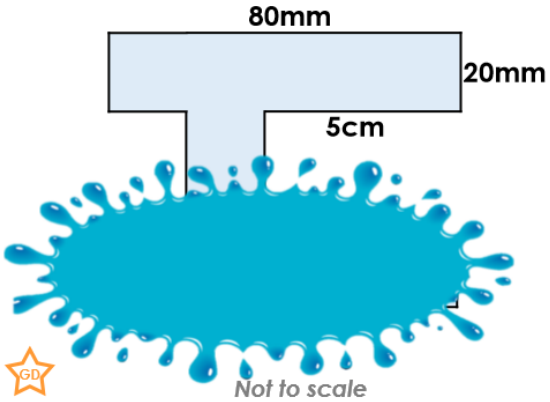

**The twelve sided shape below has a perimeter of 44cm. What are the possible missing measurements?**

Not to scale

**8b.**

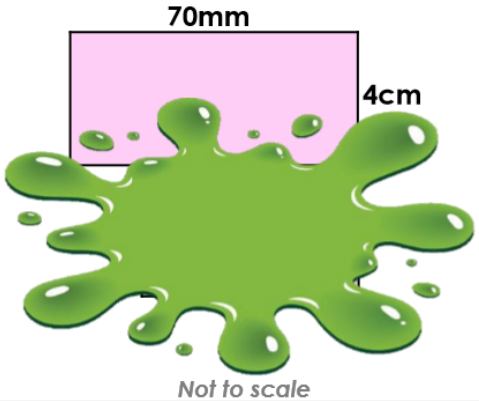

**The ten sided shape below has a perimeter of 32cm. What are the possible missing measurements?**

Not to scale

**9a.**

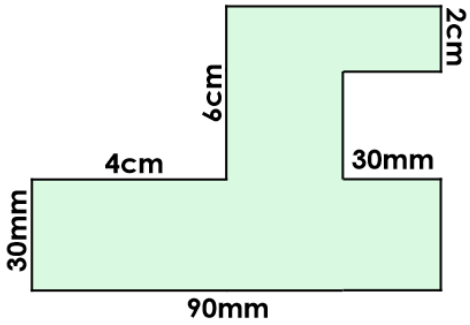

**Imran thinks that this shape has a perimeter of 40cm.**

Do you agree? Convince me.

Not to scale

**9b.**

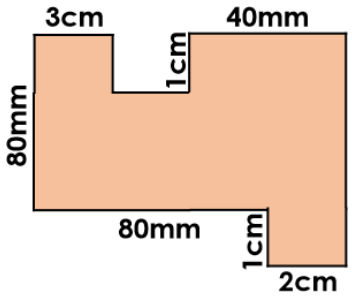

**Nina thinks that this shape has a perimeter of 42cm.**

Do you agree? Convince me.

Not to scale