Regular and Irregular Shapes

Write 'regular' or 'irregular' next to each shape, according to the properties of the shape.

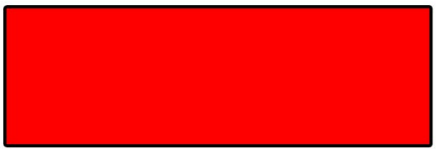

_____

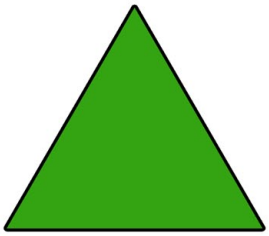

_____

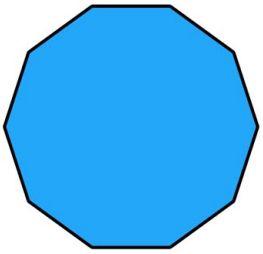

_____

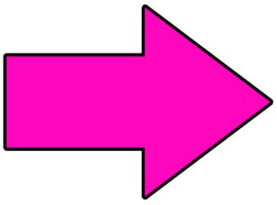

_____

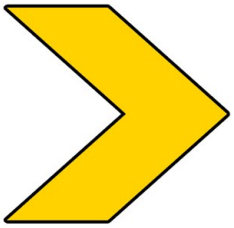

_____

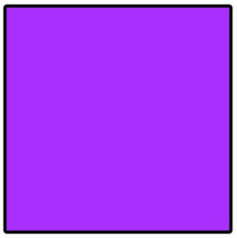

_____

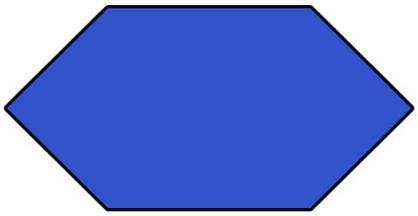

_____

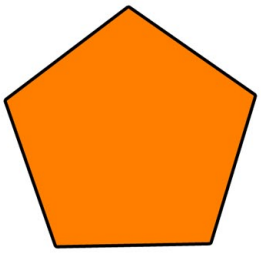

_____

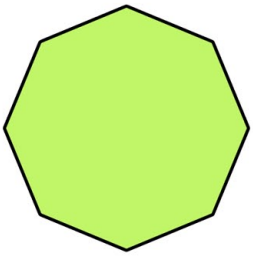

_____

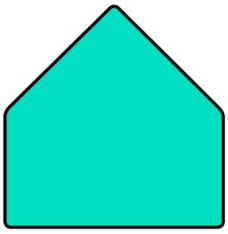

_____

Use mathematical language to explain the difference between regular and irregular shapes.

A regular shape _____

An irregular shape _____